Tell the Time: Writing the Time

I can correctly tell the time to the half-hour. (ACMMG020)

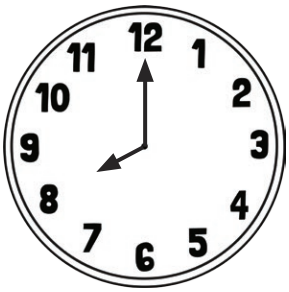

Write the time shown on each clock.

:

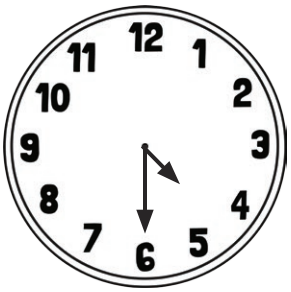

:

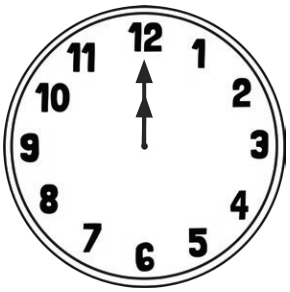

:

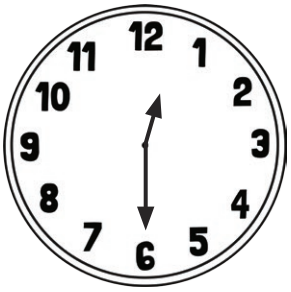

:

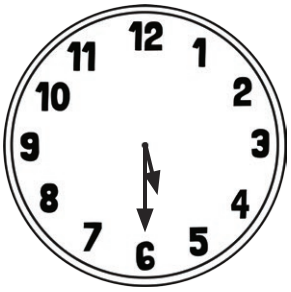

:

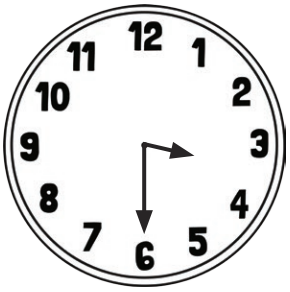

:

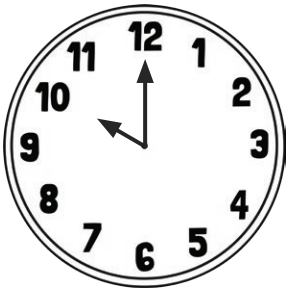

:

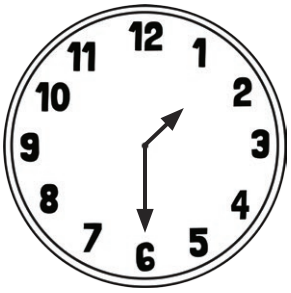

:

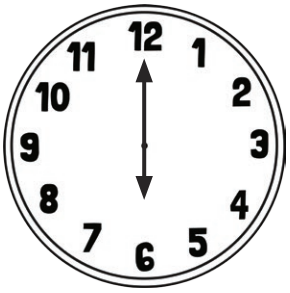

:

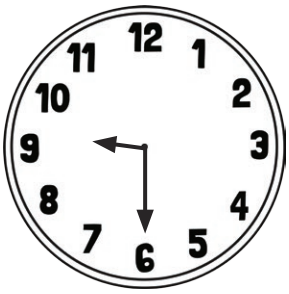

:

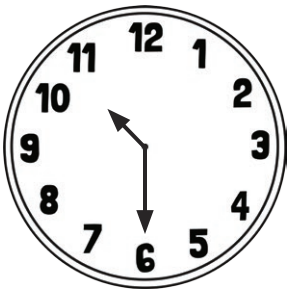

:

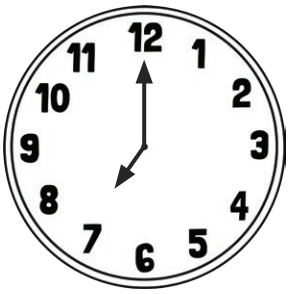

:

Tell the Time: Drawing the Time

Draw the time shown below each clock.

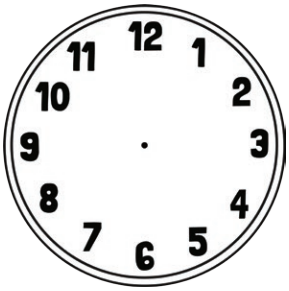

3 o'clock

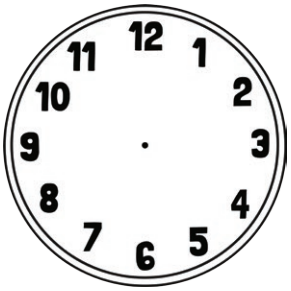

12:30

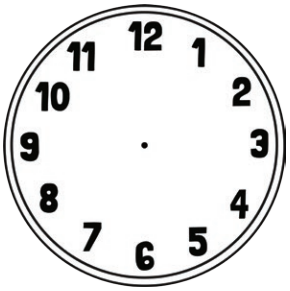

9 o'clock

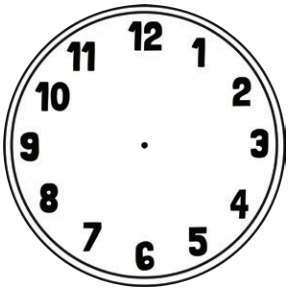

10:00

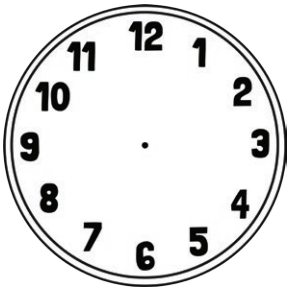

half past 3

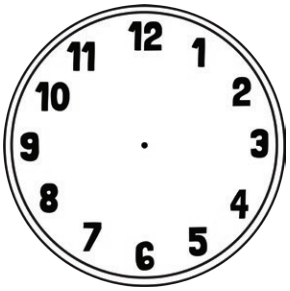

12:30

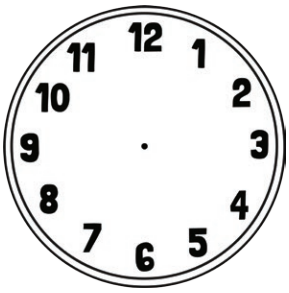

1 o'clock

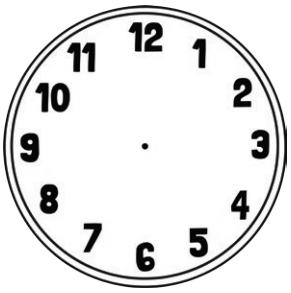

10:30

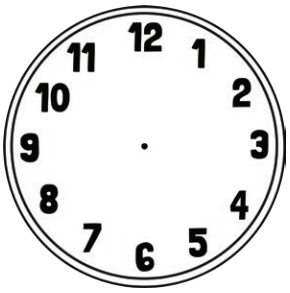

4 o'clock

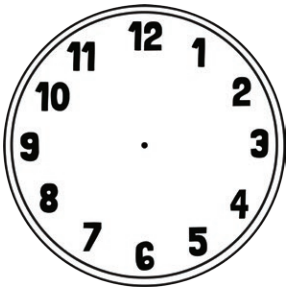

9:30

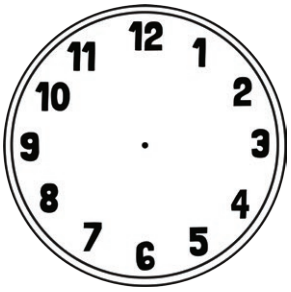

half past 7

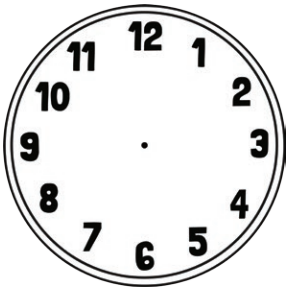

10:00

Writing the Time **Answers**

Write the time shown on each clock.

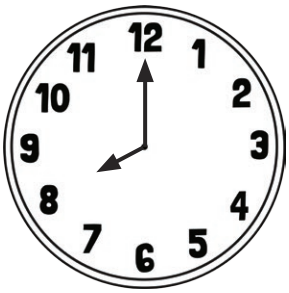

8:00

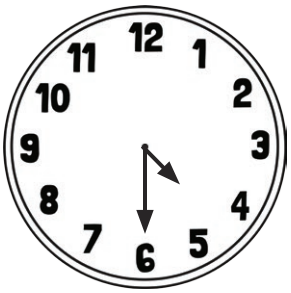

4:30

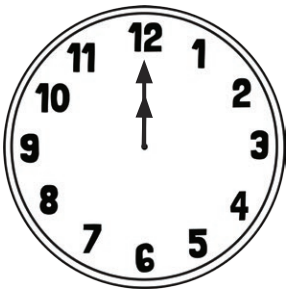

12:00

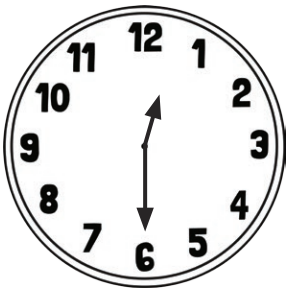

12:30

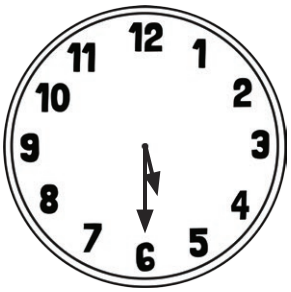

5:30

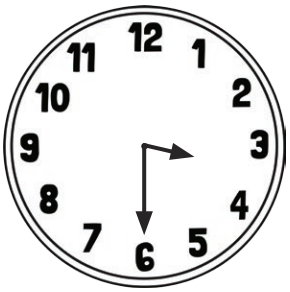

3:30

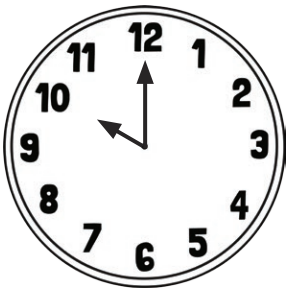

10:00

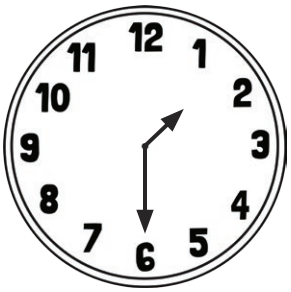

1:30

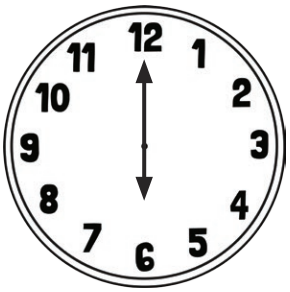

6:00

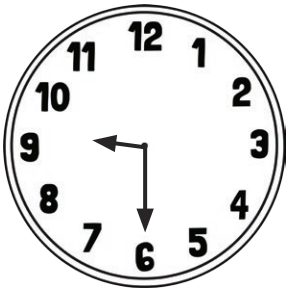

9:30

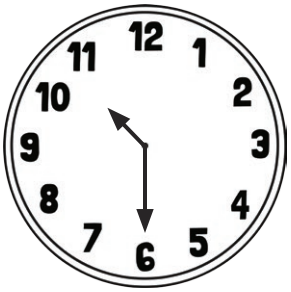

10:30

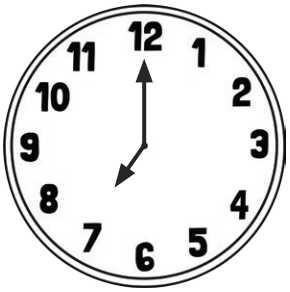

7:00

Drawing the Time **Answers**

Draw the time shown below each clock.

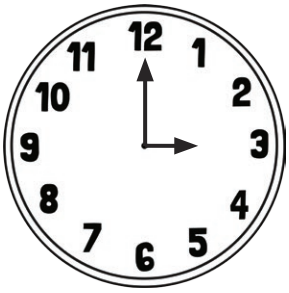

3 o'clock

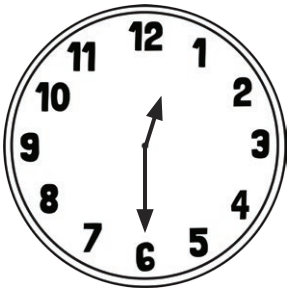

12:30

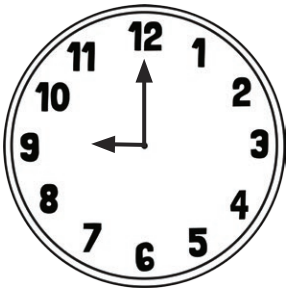

9 o'clock

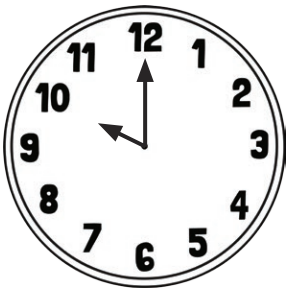

10:00

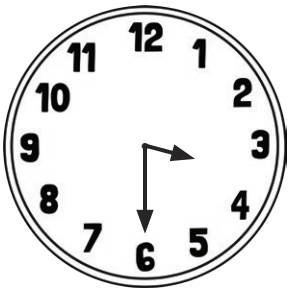

half past 3

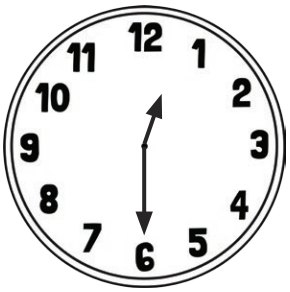

12:30

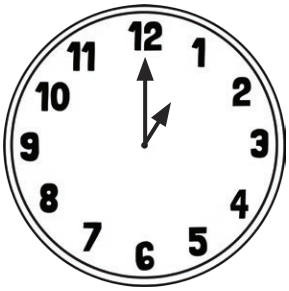

1 o'clock

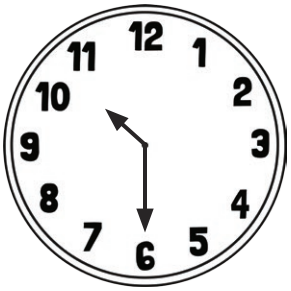

10:30

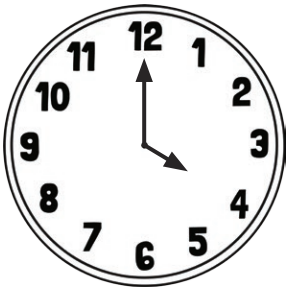

4 o'clock

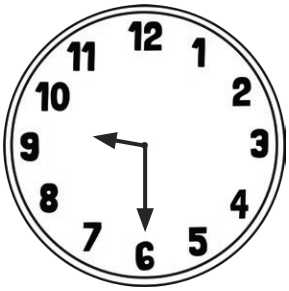

9:30

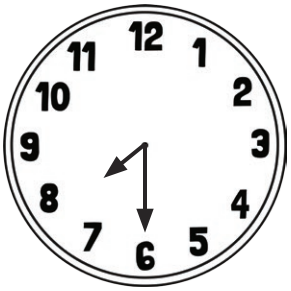

half past 7

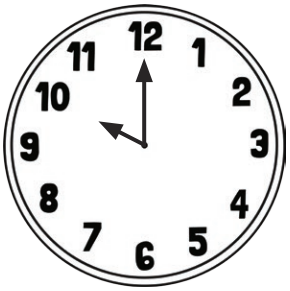

10:00

Tell the Time: Writing the Time

I can correctly tell the time to the half-hour. (ACMMG020)

Write the time shown on each clock.

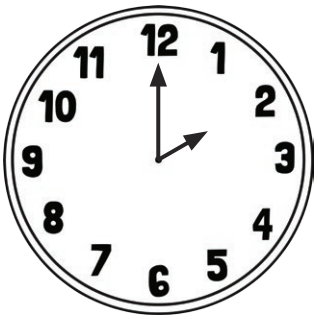

_____ o'clock

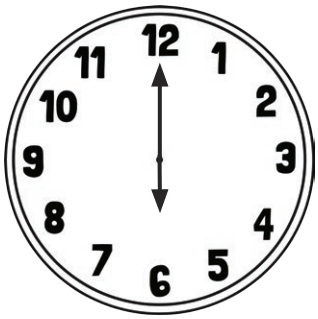

_____ o'clock

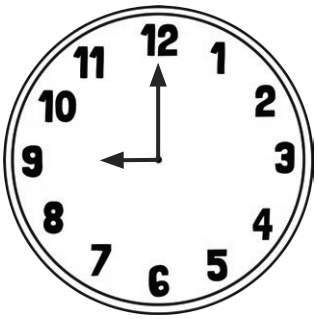

_____ o'clock

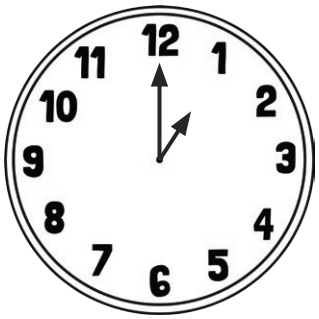

_____ o'clock

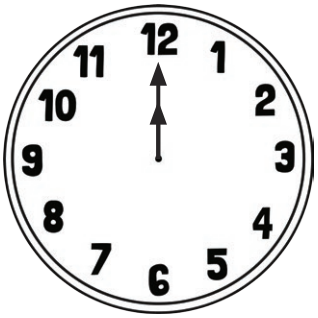

_____ o'clock

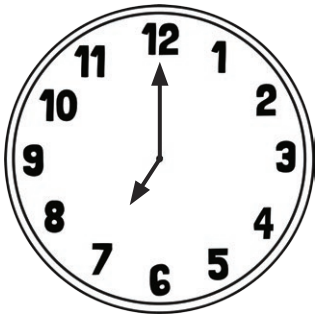

_____ o'clock

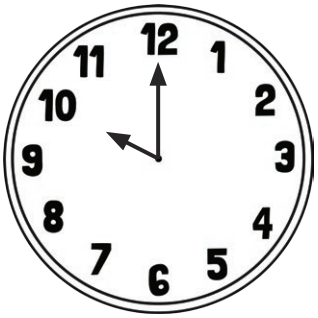

_____ o'clock

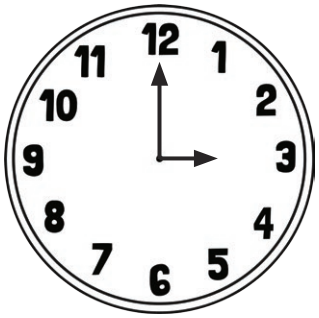

_____ o'clock

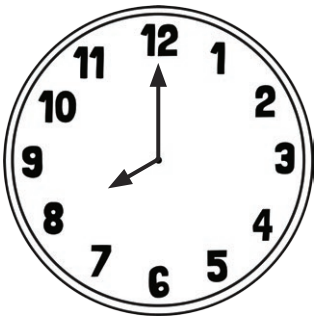

_____ o'clock

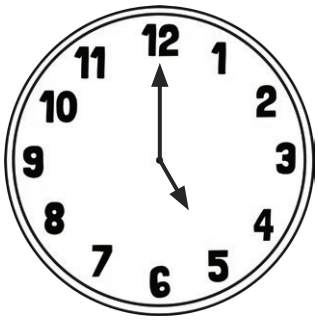

_____ o'clock

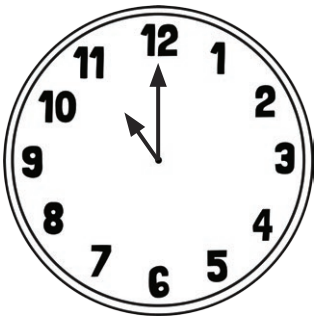

_____ o'clock

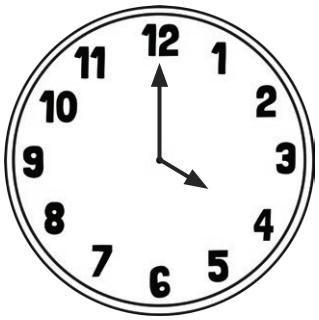

_____ o'clock

Tell the Time: Drawing the Time

Draw the time on each clock.

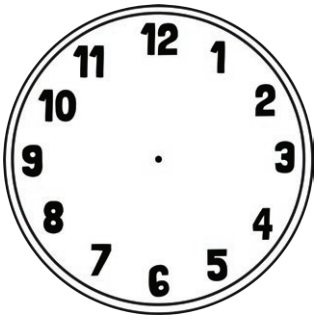

5 o'clock

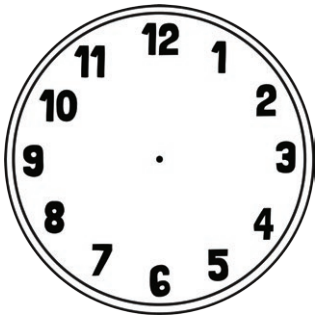

11 o'clock

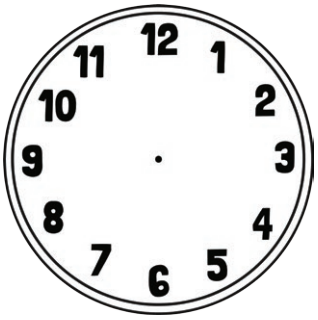

4 o'clock

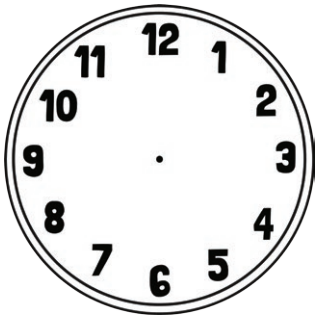

9 o'clock

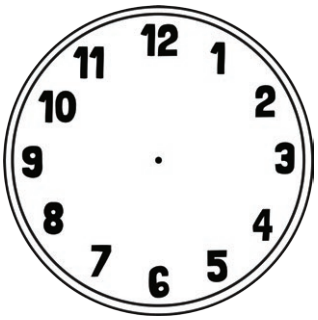

1 o'clock

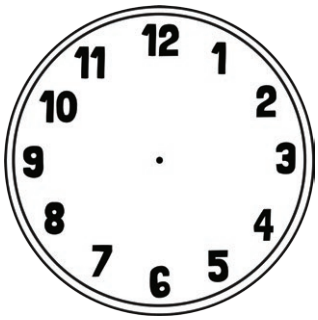

10 o'clock

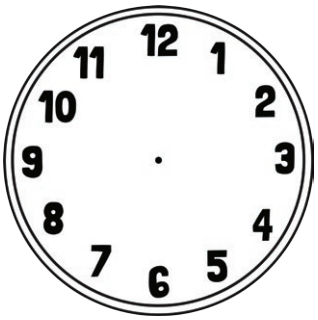

2 o'clock

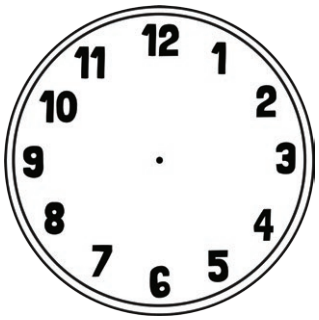

6 o'clock

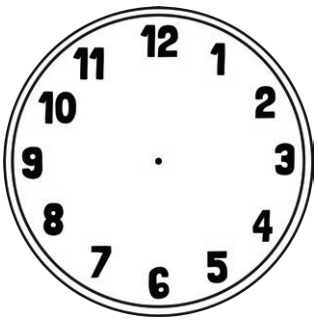

3 o'clock

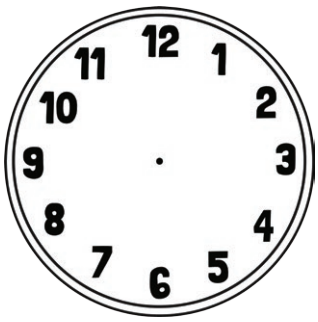

8 o'clock

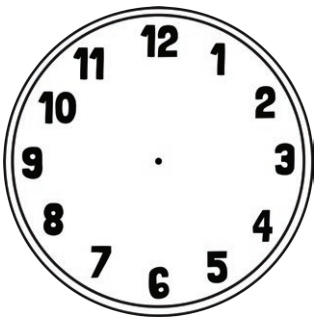

12 o'clock

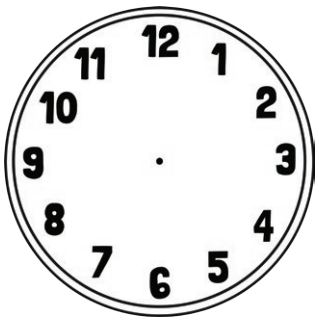

7 o'clock

Tell the Time: Writing the Time
Answers

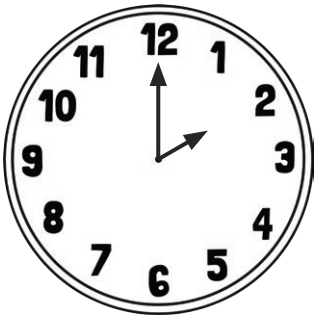

2 o'clock

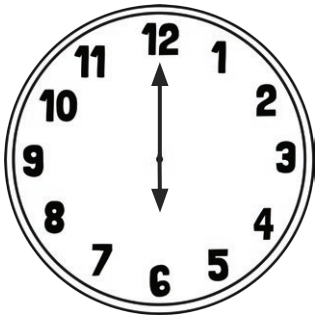

6 o'clock

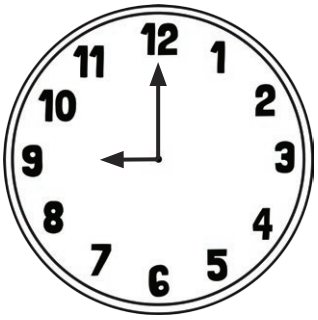

9 o'clock

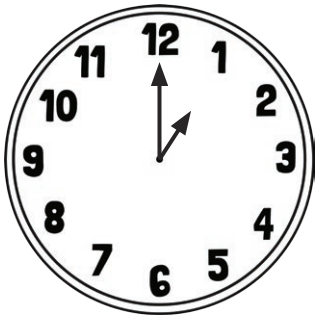

1 o'clock

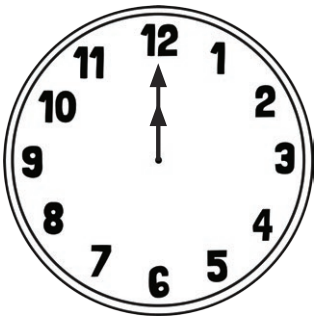

12 o'clock

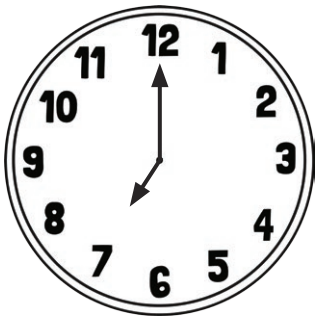

7 o'clock

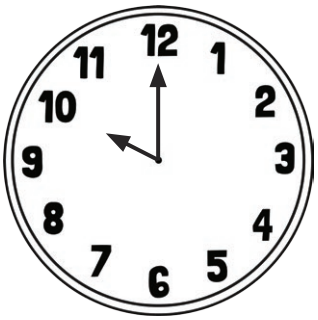

10 o'clock

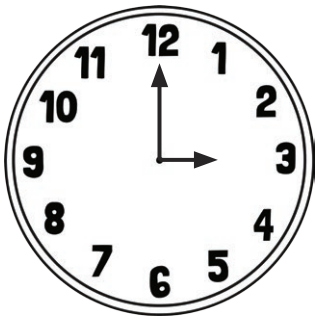

3 o'clock

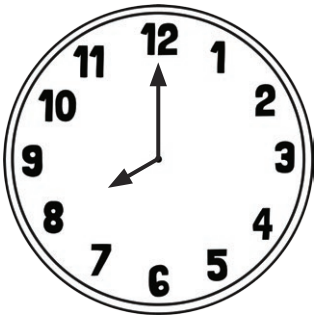

8 o'clock

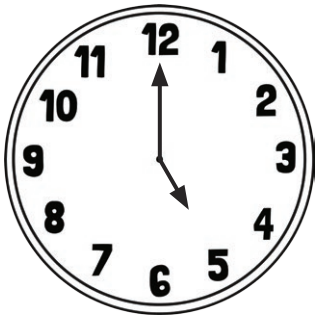

5 o'clock

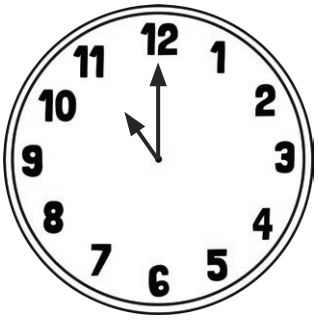

11 o'clock

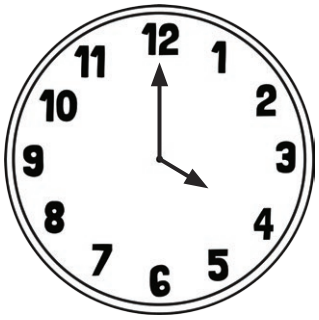

4 o'clock

Tell the Time: Drawing the Time
Answers

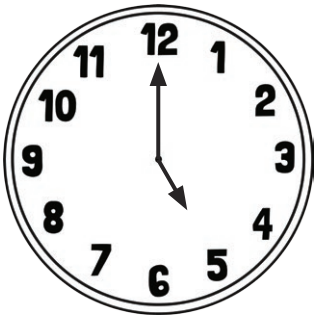

5 o'clock

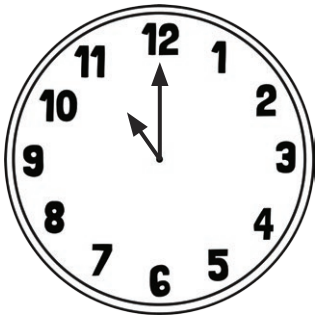

11 o'clock

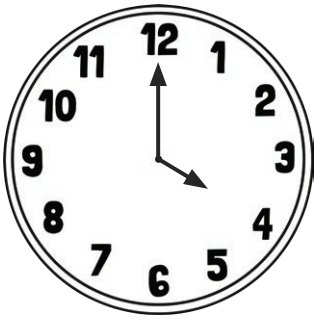

4 o'clock

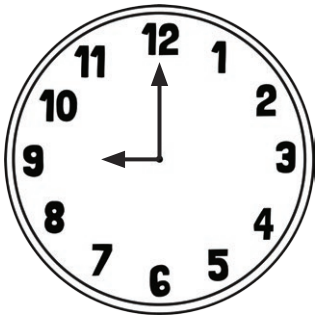

9 o'clock

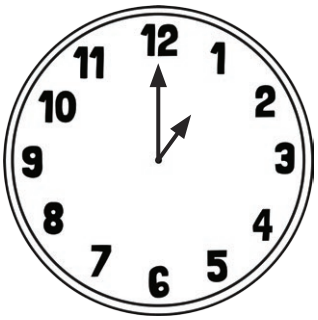

1 o'clock

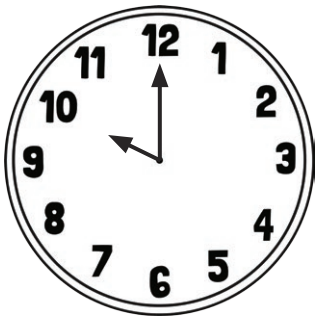

10 o'clock

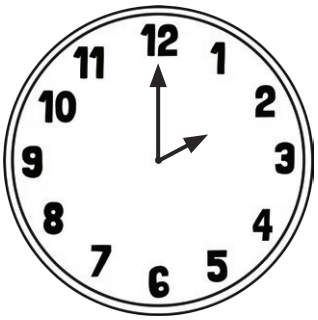

2 o'clock

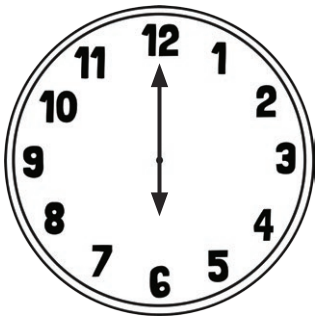

6 o'clock

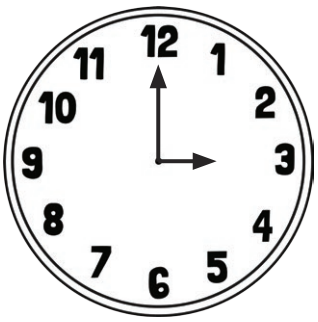

3 o'clock

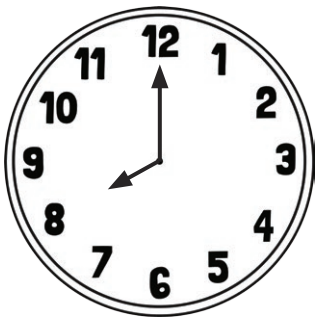

8 o'clock

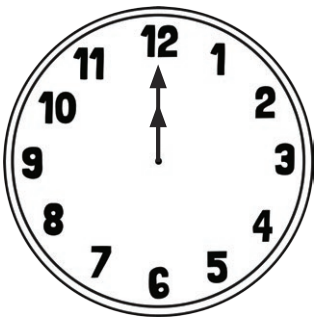

12 o'clock

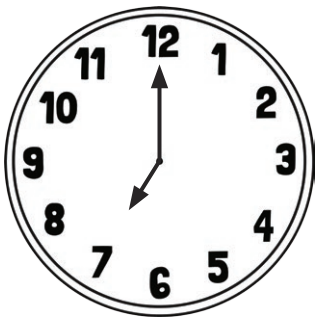

7 o'clock

Tell the Time: Writing the Time

I can correctly tell the time to the half-hour. (ACMMG020)

Write the time shown on each clock.

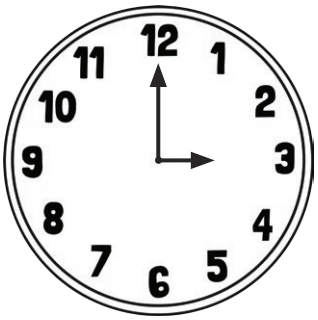

_____

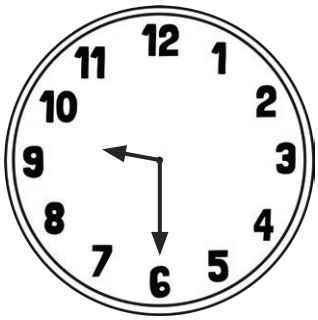

_____

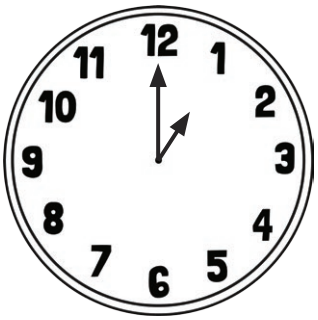

_____

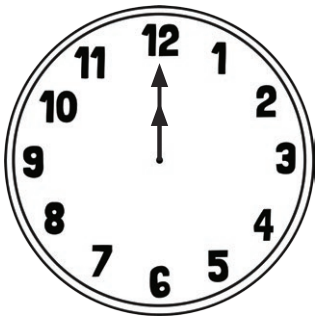

_____

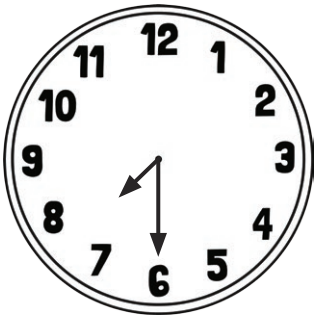

_____

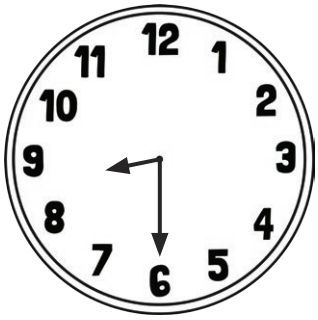

_____

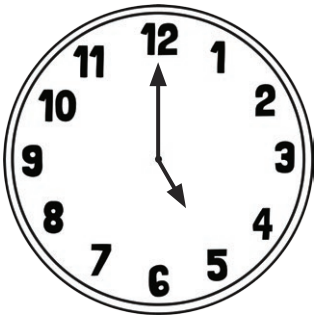

_____

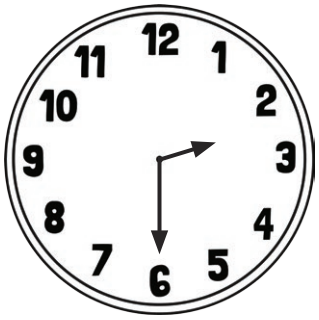

_____

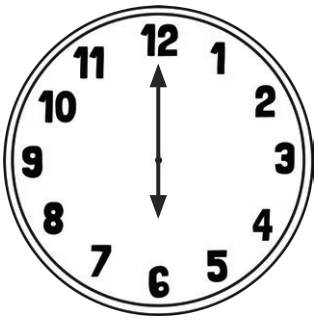

_____

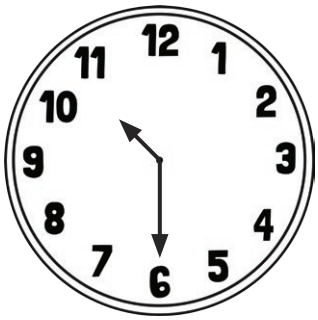

_____

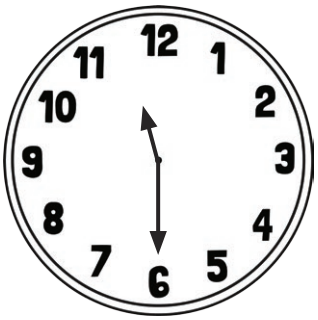

_____

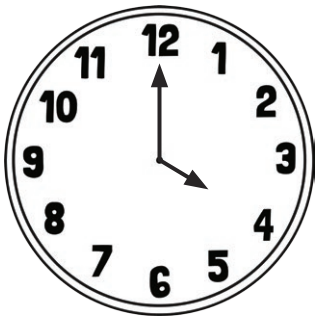

_____

Tell the Time: Drawing the Time

Draw the time on each clock.

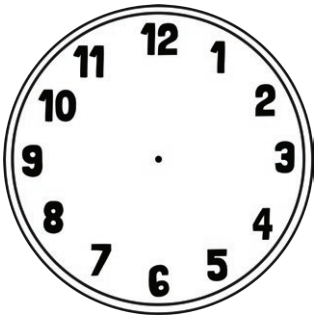

9 o'clock

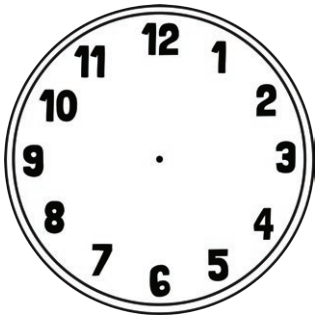

half past 3

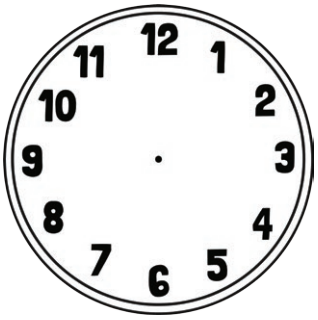

5 o'clock

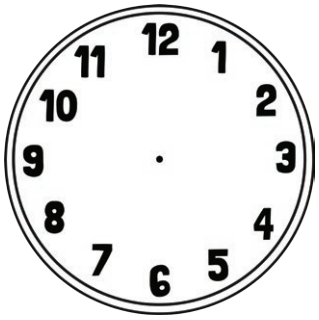

1 o'clock

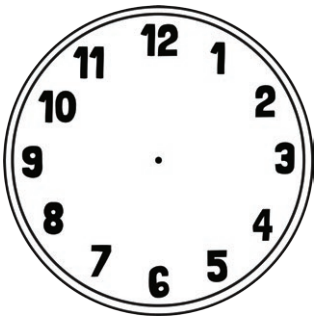

half past 7

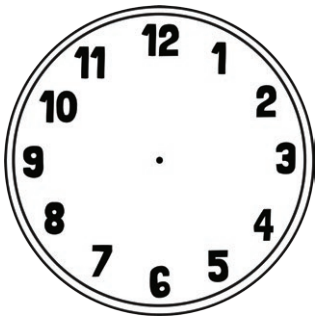

half past 8

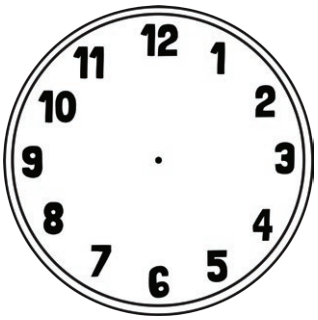

10 o'clock

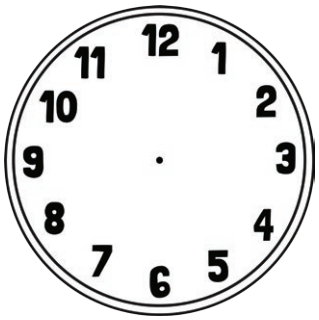

half past 12

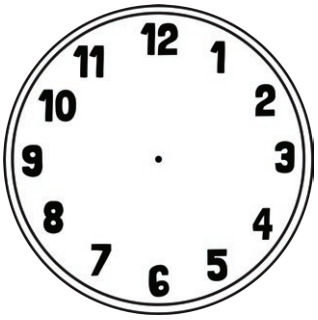

11 o'clock

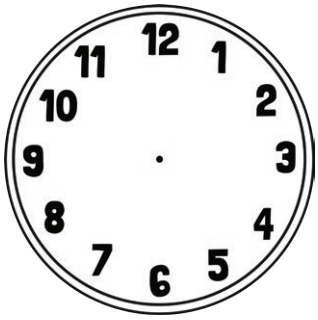

half past 4

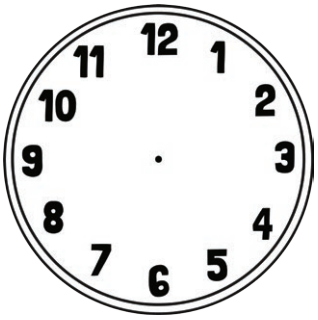

half past 6

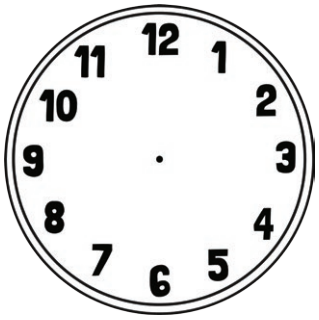

2 o'clock

Tell the Time: Writing the Time
Answers

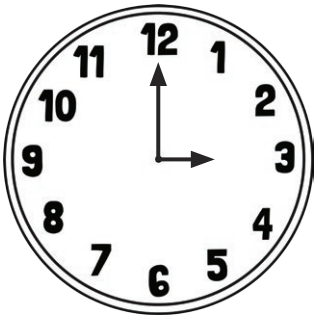

3 o'clock

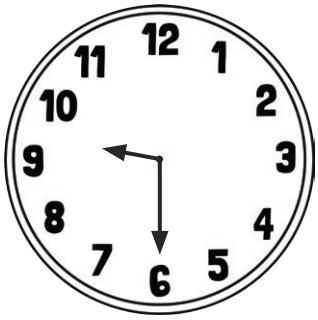

half past 9

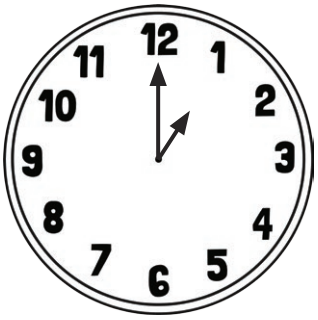

1 o'clock

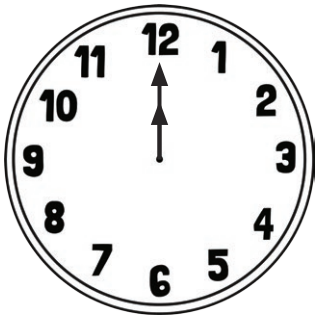

12 o'clock

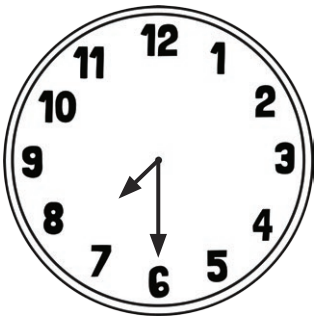

half past 7

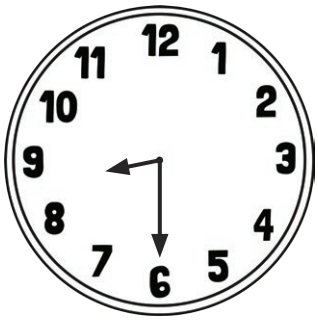

half past 8

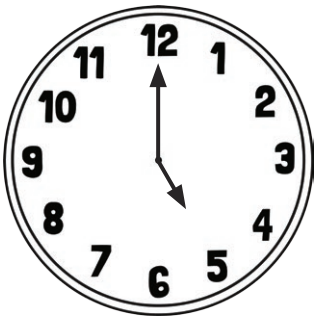

5 o'clock

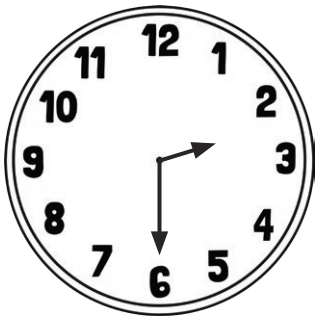

half past 2

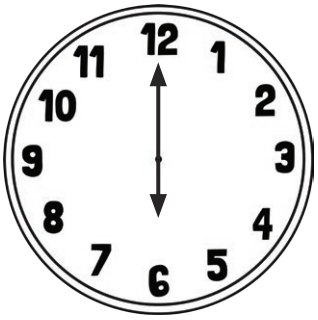

6 o'clock

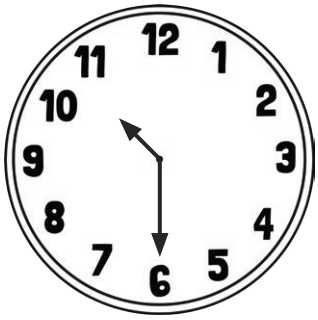

half past 10

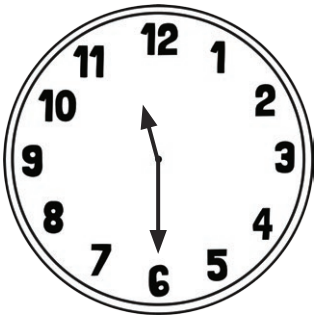

half past 11

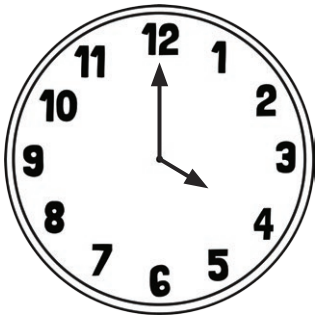

4 o'clock

Tell the Time: Drawing the Time
Answers

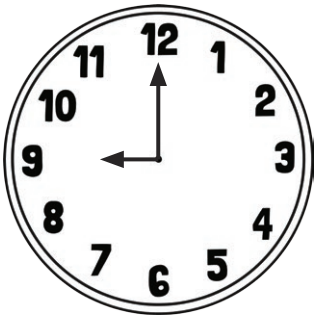

9 o'clock

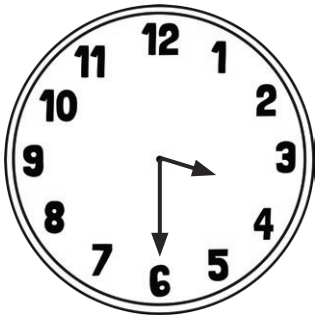

half past 3

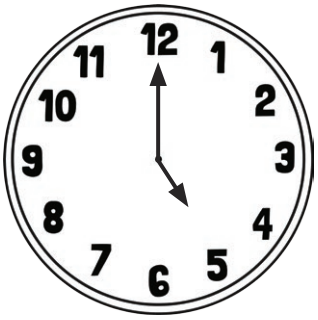

5 o'clock

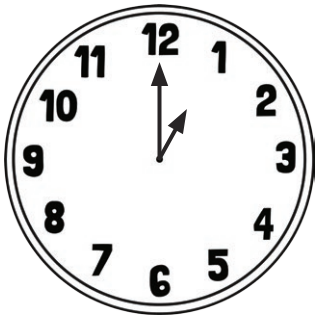

1 o'clock

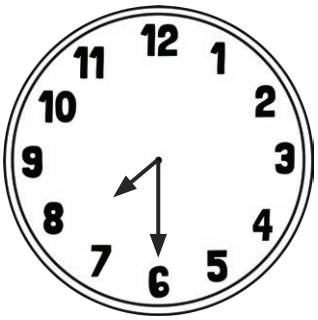

half past 7

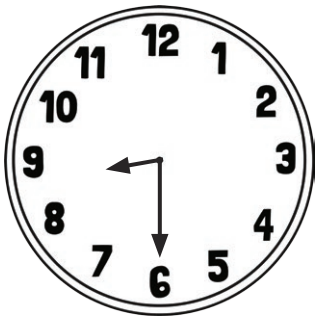

half past 8

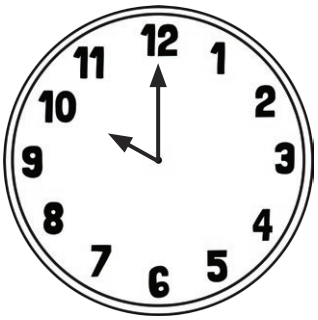

10 o'clock

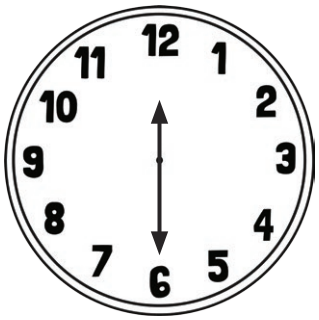

half past 12

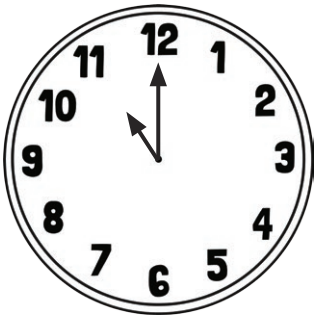

11 o'clock

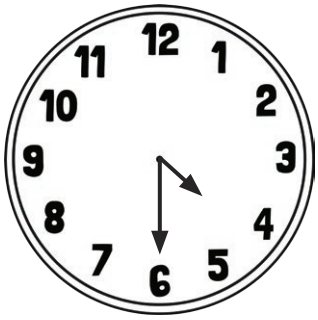

half past 4

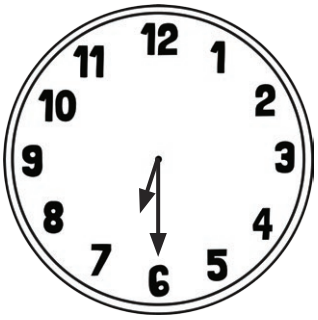

half past 6

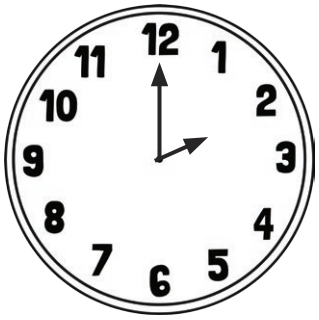

2 o'clock